Graph Absolute Value
03/21/2012

Student Name: _____

Class: _____

Date: _____

Instructions: **Read each question carefully and select the correct answer.**

1. Choose the correct graph for the equation below.

$y = - |x| - 5$

A. 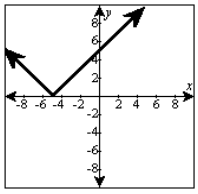

B. 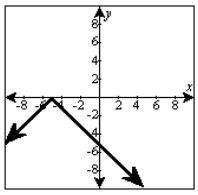

C. 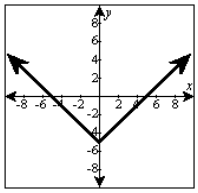

D. 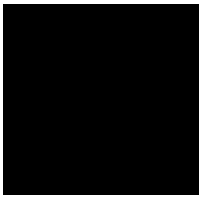

2. Choose the correct graph for the equation below.

$y = |x| + 3$

A. 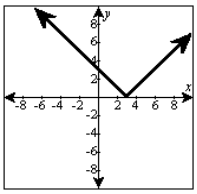

B. 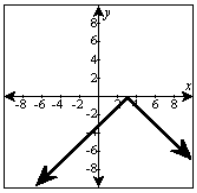

C. 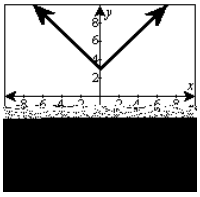

D. 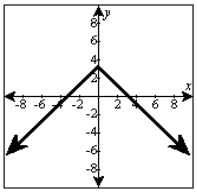

3.

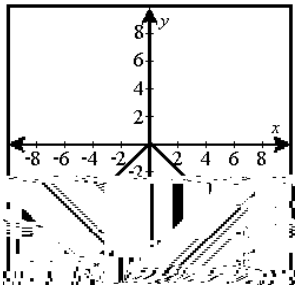

Choose the equation that represents the graph below.

A. $y = -|x|$
B. $y = |x|$
C. $y = |x - 1|$
D. $y = |-x|$

4. Choose the correct graph for the equation below.

$y = |x| - 1$

A. 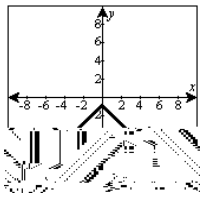

B. 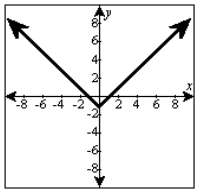

C. 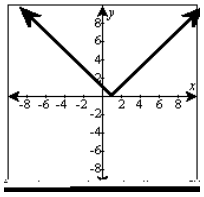

D. 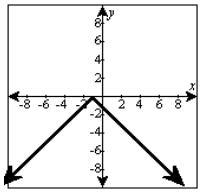